Matching Tally to Bar Graphs

Name:

Match each table with the appropriate graph.

1)

Day	Hours Worked
Mon	𝍸
Tue	𝍸 |
Wed	|||
Thu	𝍸 |||
Fri	|||

2)

Day	Hours Worked
Mon	||
Tue	𝍸 ||||
Wed	||||
Thu	𝍸
Fri	||||

3)

Day	Hours Worked
Mon	𝍸 ||
Tue	|
Wed	|||
Thu	𝍸 ||||
Fri	|||

4)

Day	Hours Worked
Mon	||
Tue	|||
Wed	𝍸
Thu	𝍸 |
Fri	𝍸 ||||

5)

Day	Hours Worked
Mon	||
Tue	||||
Wed	𝍸
Thu	𝍸 ||||
Fri	𝍸 |

6)

Day	Hours Worked
Mon	|||
Tue	||
Wed	𝍸 ||||
Thu	𝍸 𝍸
Fri	|||

A.

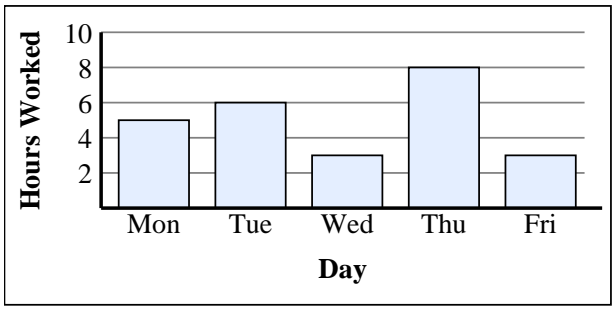

B.

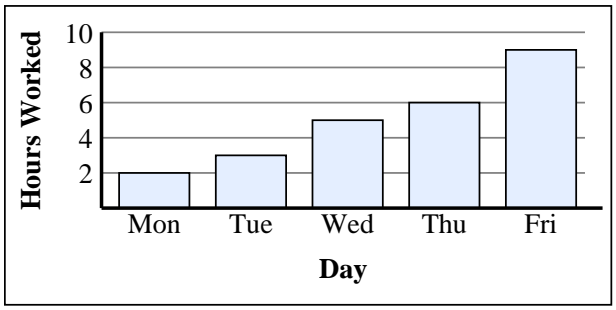

C.

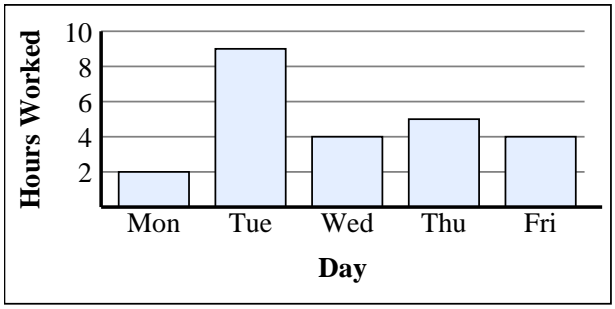

D.

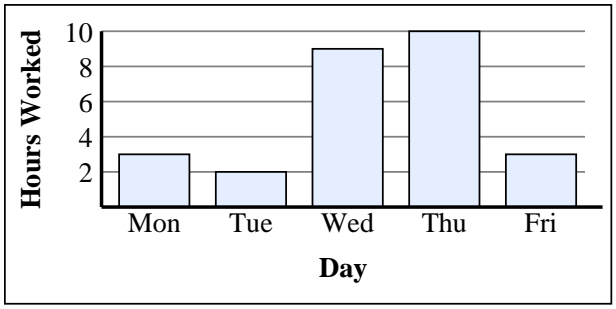

E.

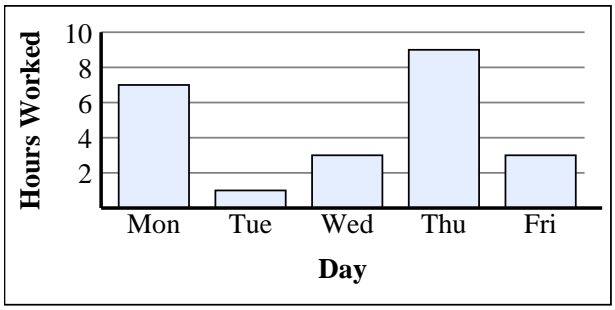

F.

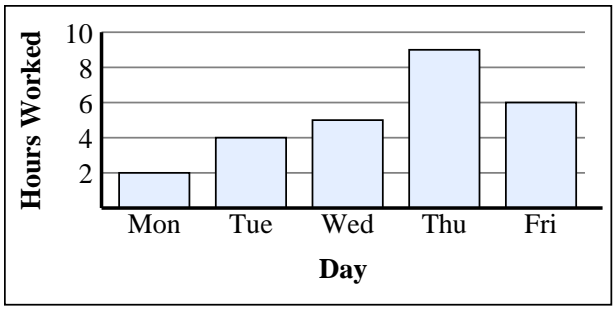

Answers

1. _____
2. _____
3. _____
4. _____
5. _____
6. _____

Matching Tally to Bar Graphs

Name: **Answer Key**

Match each table with the appropriate graph.

1)

Day	Hours Worked
Mon	𝍸
Tue	𝍸 I
Wed	III
Thu	𝍸 IIII
Fri	III

2)

Day	Hours Worked
Mon	II
Tue	𝍸 IIII
Wed	IIII
Thu	𝍸
Fri	IIII

3)

Day	Hours Worked
Mon	𝍸 II
Tue	I
Wed	III
Thu	𝍸 IIII
Fri	III

4)

Day	Hours Worked
Mon	II
Tue	III
Wed	𝍸
Thu	𝍸 I
Fri	𝍸 IIII

5)

Day	Hours Worked
Mon	II
Tue	IIII
Wed	𝍸
Thu	𝍸 IIII
Fri	𝍸 I

6)

Day	Hours Worked
Mon	III
Tue	II
Wed	𝍸 IIII
Thu	𝍸 𝍸
Fri	III

A.

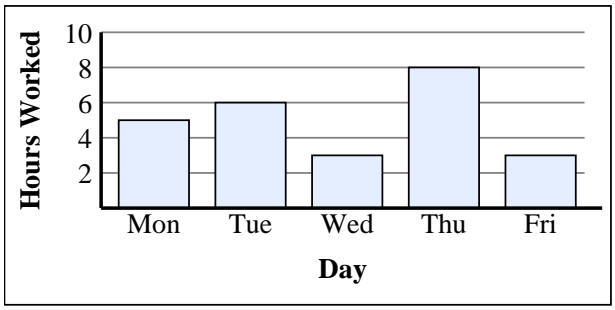

B.

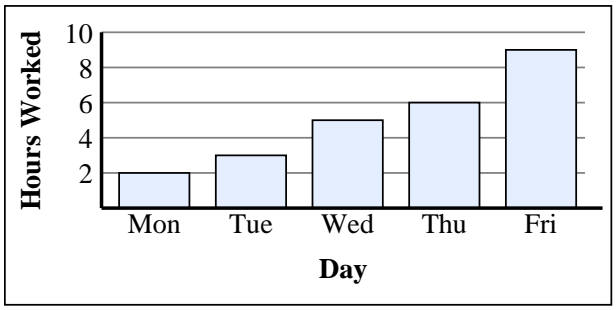

C.

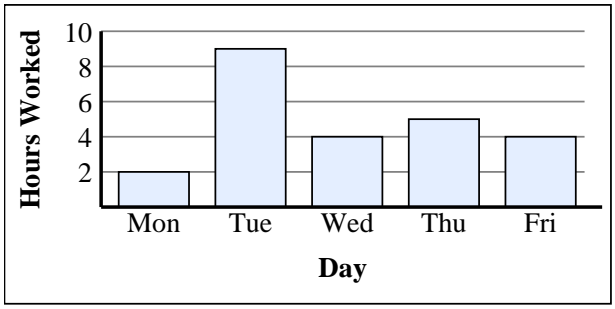

D.

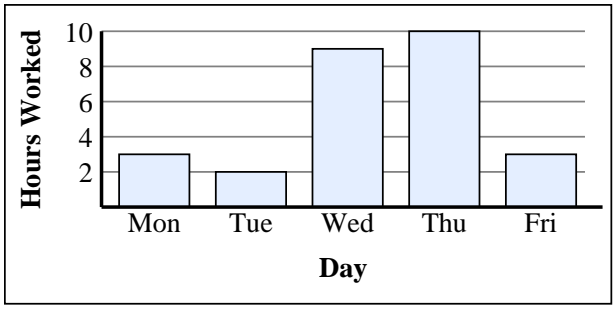

E.

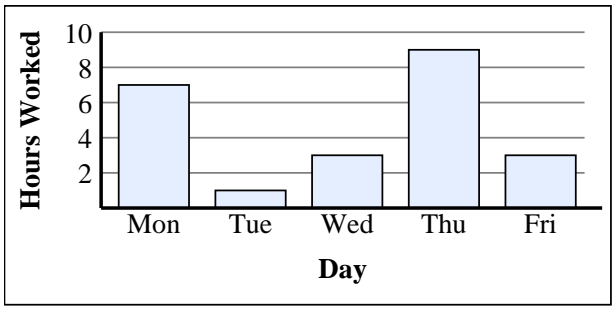

F.

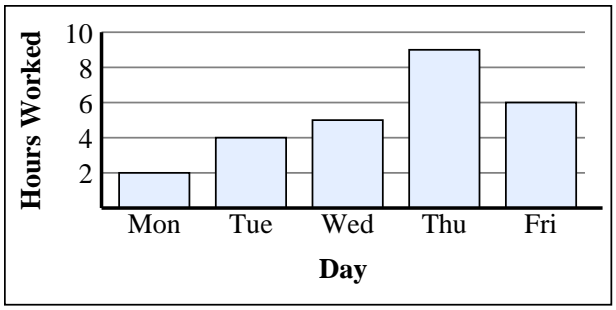

Answers

1. A
2. C
3. E
4. B
5. F
6. D